Date: _____

LC: I can compare the capacity of containers using non-standard measurements.

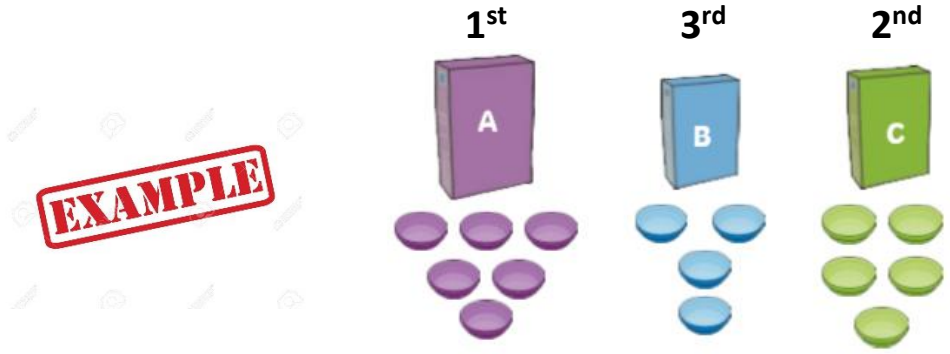

We can measure the capacity of containers using non-standard units, like bowls, to help us order them from the largest to the smallest:

Complete the comparative sentences about the capacities of the cartons:

larger *smaller*

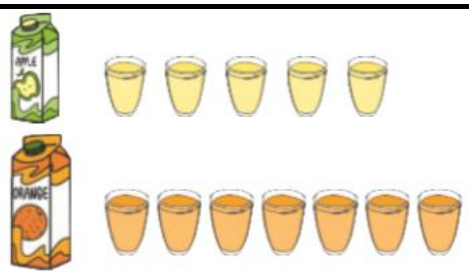	The apple juice carton has a _____ capacity than the orange juice carton.
	The orange juice carton has a _____ capacity than the apple juice carton.

Write 1st, 2nd and 3rd to order the containers from largest to smallest:

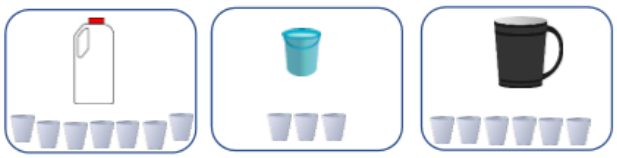	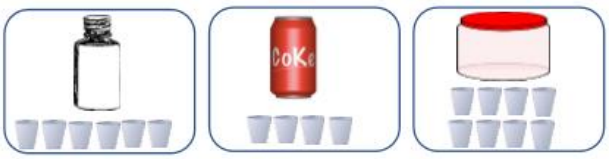
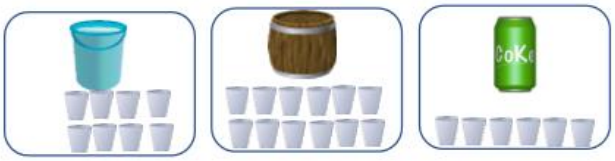	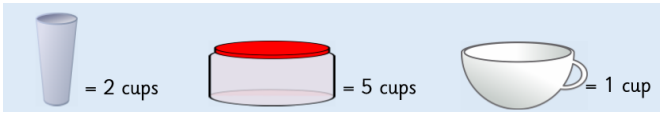

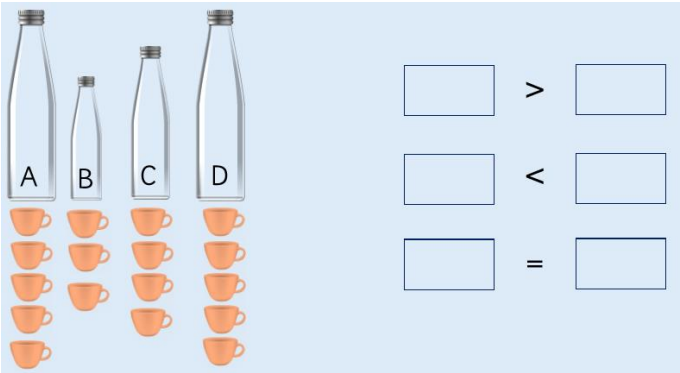

Challenge: Write the letter of the bottles to complete the comparisons with symbols:

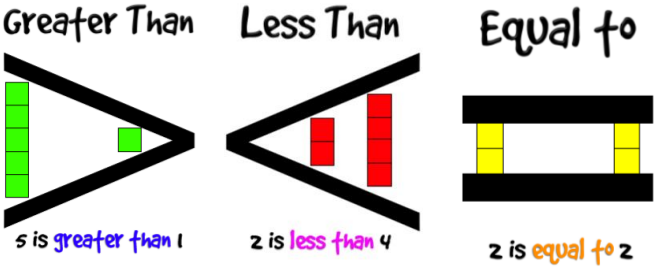

Use these pictures of the comparison symbols to help you: